Tissues of the Body

Twelve tissue types are diagrammed in Figure 3-6. Identify each tissue type by inserting the correct name in the blank below it on the diagram.

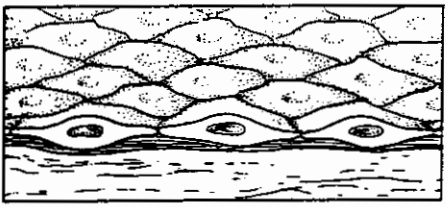

A _____

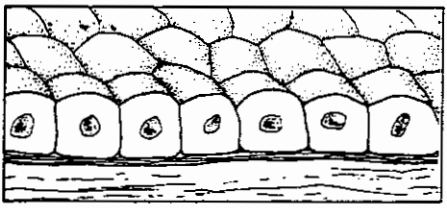

B _____

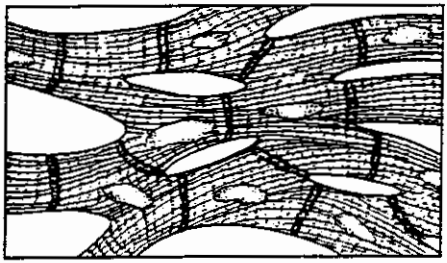

C _____

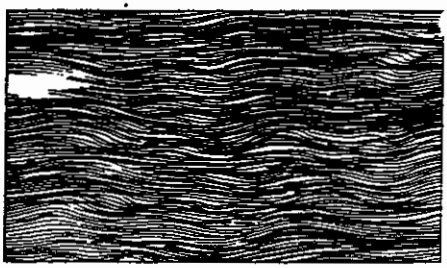

D _____

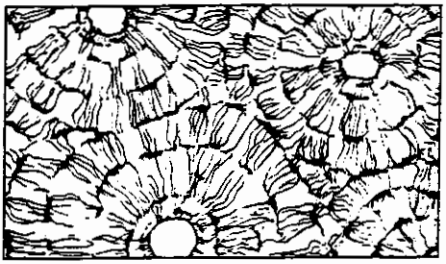

E _____

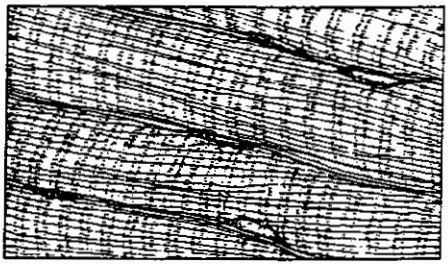

F _____

Figure 3-6, A – F

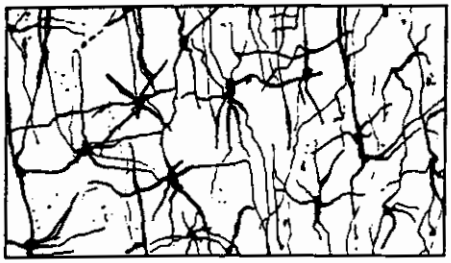

G _____

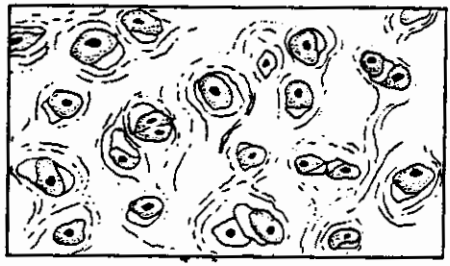

H _____

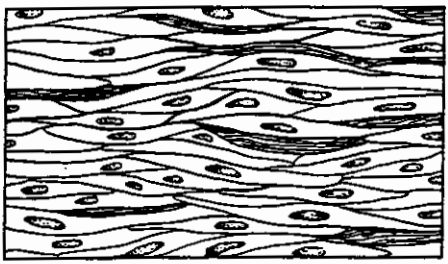

I _____

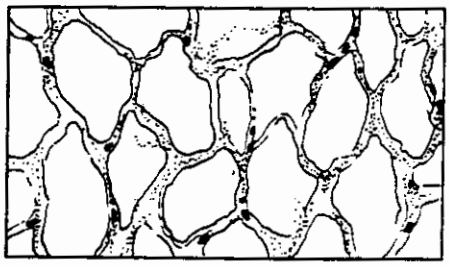

J _____

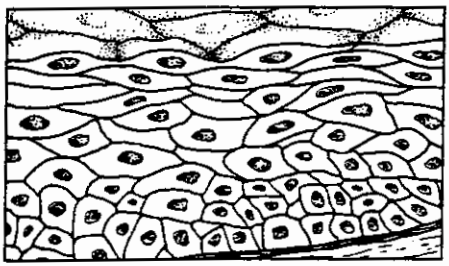

K _____

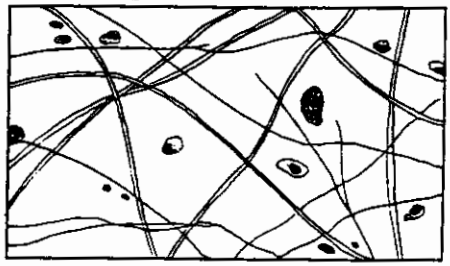

L _____

Figure 3-6, G – L